OCR
RECOGNISING ACHIEVEMENT

ADVANCED GCE

GEOGRAPHY

Global Issues

F763/I/2

INSERT 2 – RESOURCE BOOKLET

Tuesday 14 June 2011
Afternoon

Duration: 2 hours 30 minutes

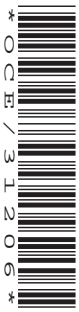

INFORMATION FOR CANDIDATES

- This document consists of **8** pages. Any blank pages are indicated.

INSTRUCTION TO EXAMS OFFICER / INVIGILATOR

- Do not send this insert for marking; it should be retained in the centre or destroyed.

© OCR 2011 [L/500/8458]
DC (LEO/SW) 31206/6

OCR is an exempt Charity

2

Earth hazards

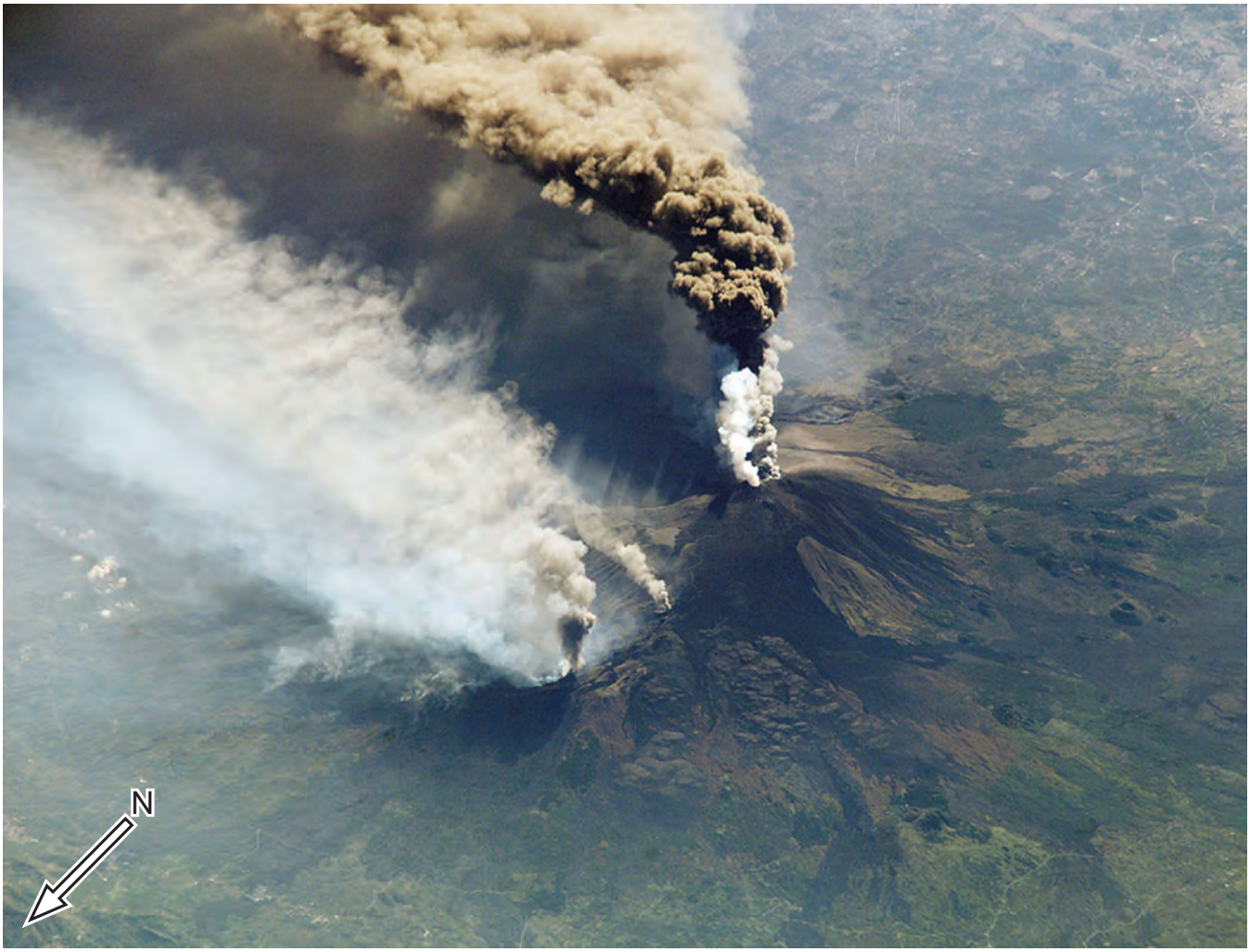

Fig. 1

Volcanic eruptions on Mount Etna, Sicily

© OCR 2011

Ecosystems and environments under threat

Fig. 2

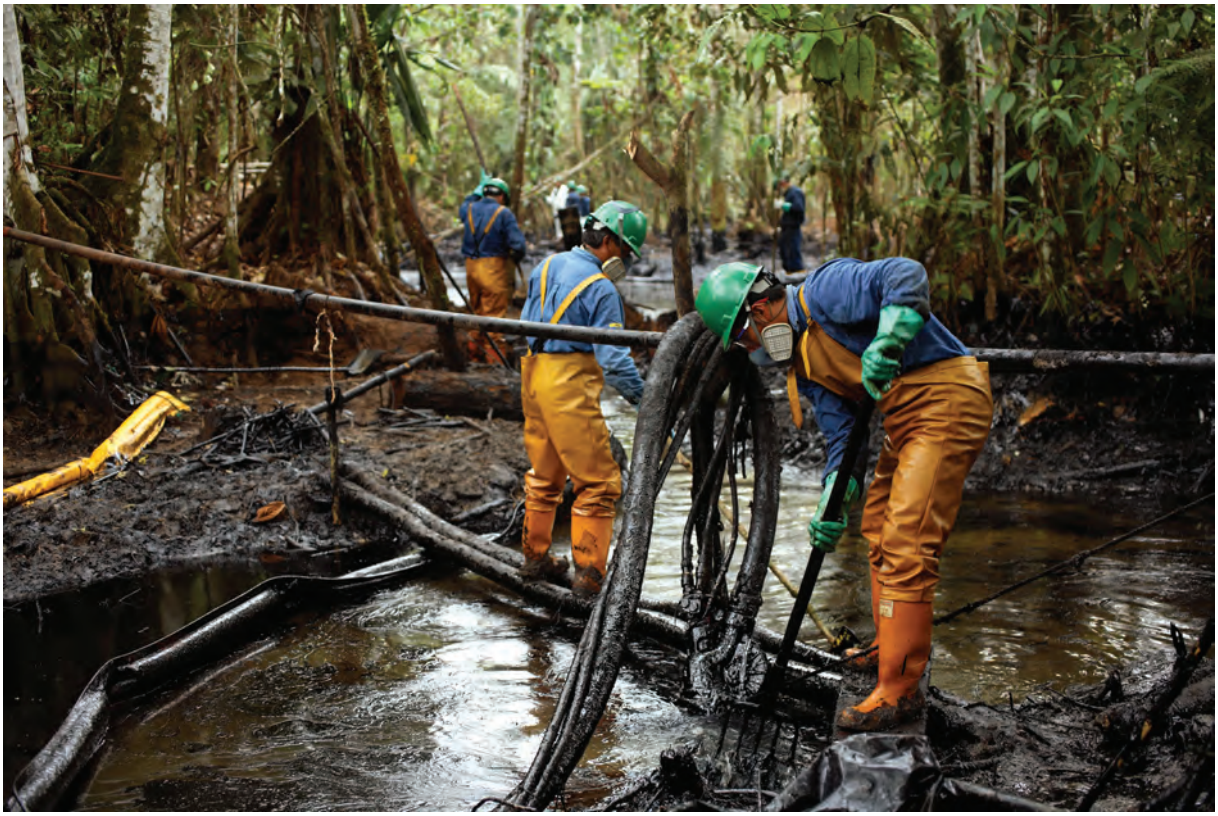

An oil spill in part of the Amazon Basin, Ecuador

© OCR 2011

Climatic hazards

Fig. 3

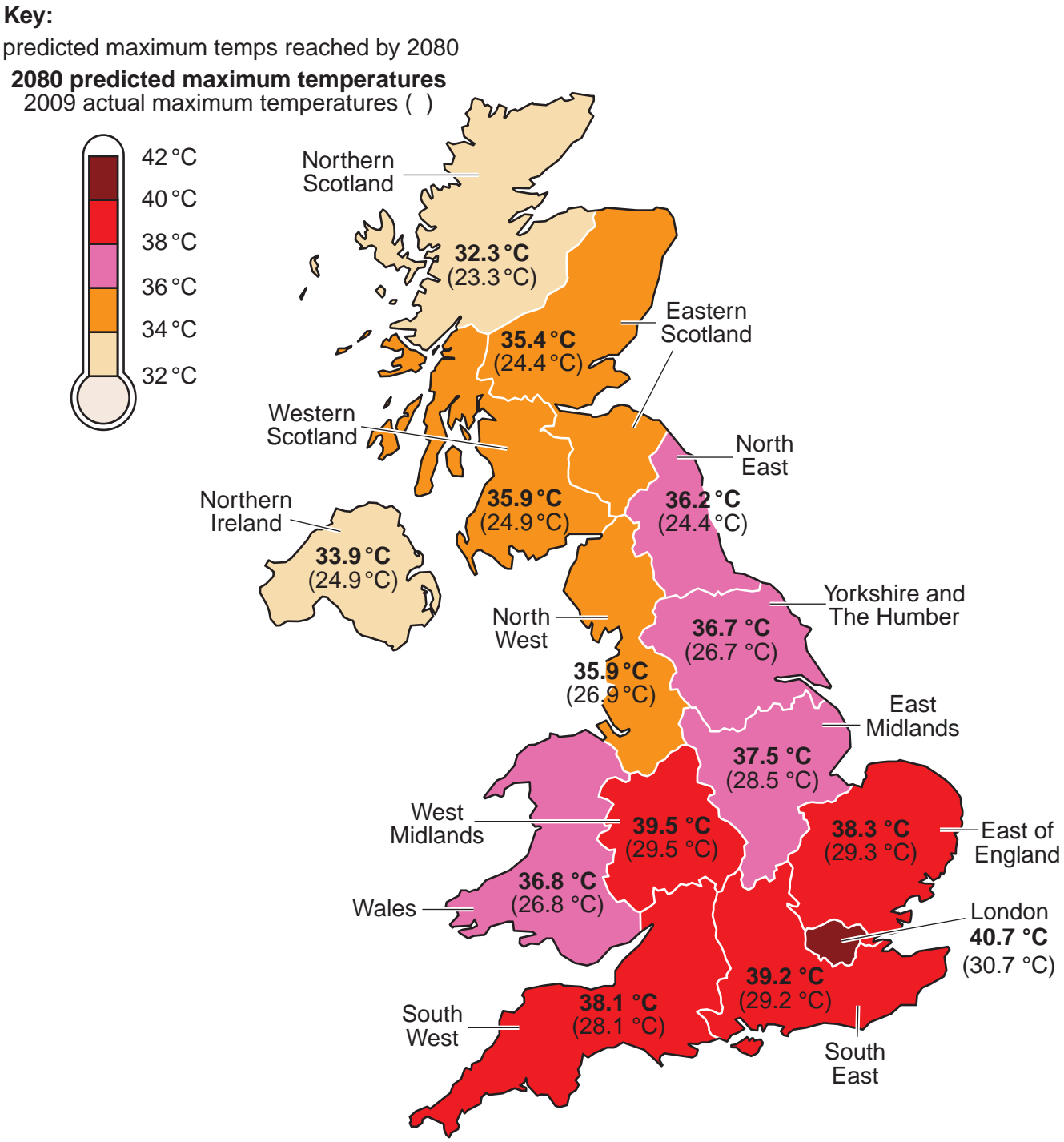

Summer temperature data for the UK

Population and resources

Fig. 4

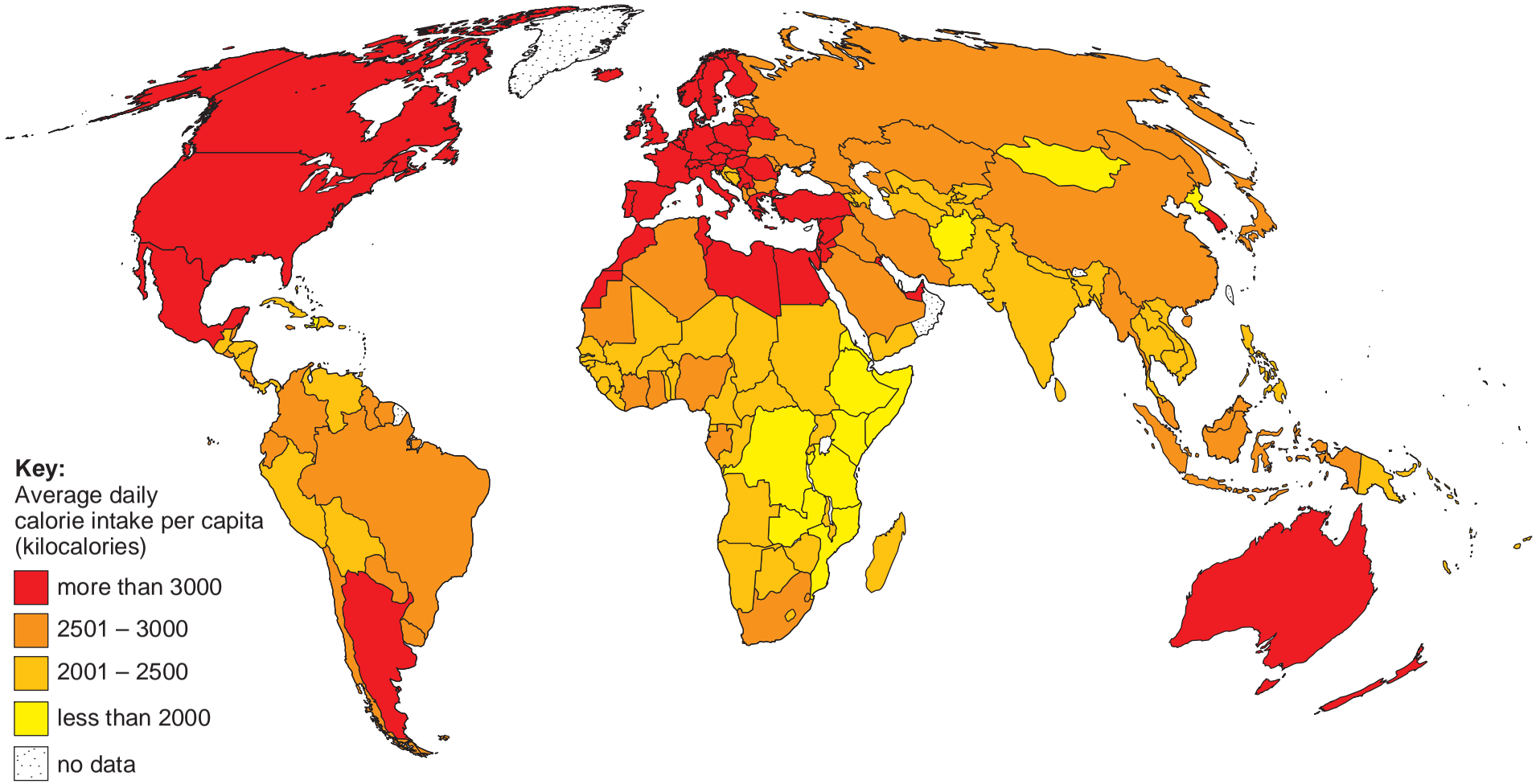

Global patterns of average daily calorie intake per capita, 2010

PMT

Globalisation

Fig. 5

Trade statistics for three countries for 2007

Trade statistic	Germany	South Korea	Uganda
% share of global exports	9.54	2.83	0.01
% share of global imports	7.42	2.51	0.02
Rank in value of global exports of goods	1	11	126
Rank in value of global exports of services	3	21	128

Rank positions out of 172 countries

© OCR 2011

Development and inequalities

Fig. 6

Extract adapted from an article about development

‘Economic development is commonly accepted as something every country should aim for because it brings increased prosperity.

For much of the past century, economic development has been centred in Europe, North America and Japan. High levels of economic growth have led to great purchasing power and a high standard of living.

The focus on oil as a key ingredient in modern economies, especially in the past eighty years, has given countries producing it, such as Saudi Arabia, a substantial boost to their incomes. There are some other countries who have managed to raise their economic position through manufacturing, such as Taiwan.

For many countries outside these groups and in particular in sub-Saharan Africa, it has been an uphill struggle to generate economic development.’

© OCR 2011

OCR
RECOGNISING ACHIEVEMENT

Copyright Information

OCR is committed to seeking permission to reproduce all third-party content that it uses in its assessment materials. OCR has attempted to identify and contact all copyright holders whose work is used in this paper. To avoid the issue of disclosure of answer-related information to candidates, all copyright acknowledgements are reproduced in the OCR Copyright Acknowledgements Booklet. This is produced for each series of examinations and is freely available to download from our public website (www.ocr.org.uk) after the live examination series.

If OCR has unwittingly failed to correctly acknowledge or clear any third-party content in this assessment material, OCR will be happy to correct its mistake at the earliest possible opportunity.

For queries or further information please contact the Copyright Team, First Floor, 9 Hills Road, Cambridge CB2 1GE.

OCR is part of the Cambridge Assessment Group; Cambridge Assessment is the brand name of University of Cambridge Local Examinations Syndicate (UCLES), which is itself a department of the University of Cambridge.

© OCR 2011